GCSE Maths worksheet 20

Name _____ Group _____

Don't use a calculator. Do all your working on this sheet. Answer all the questions.

1	Name each of the angles below... 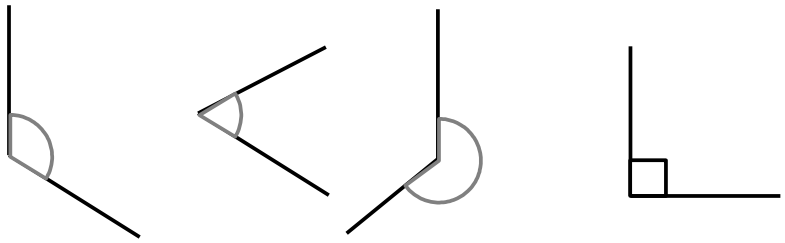	
2	The diagram below is not drawn accurately. 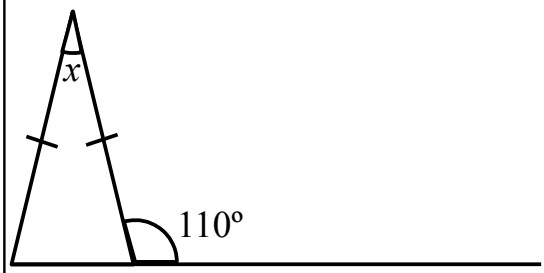 a) Work out the size of angle x b) Give a reason for each step	

3	<u>Work out</u> the value of angle x. 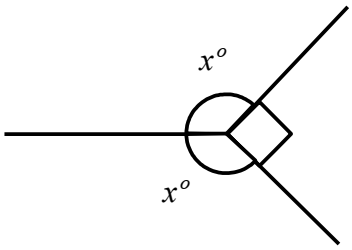 	
4	Work out the value of x^o. 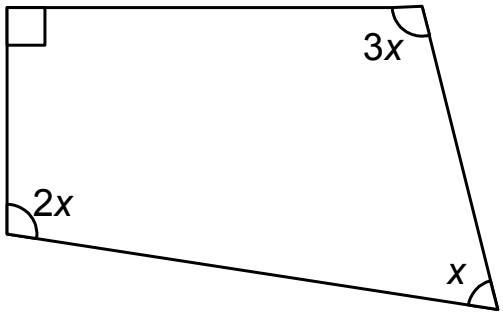 	
5	Work out the value of x^o. 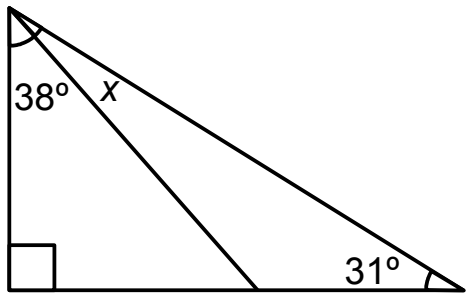 	